SUBTRAKSJON MED epler

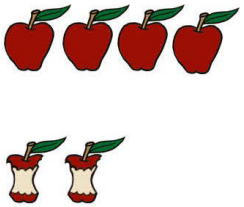

Tell eplene som har falt ned fra treet og hvor mange av de som er spist. Skriv regnestykket og finn hvor mange det er igjen.

____ – ____

____ = ____

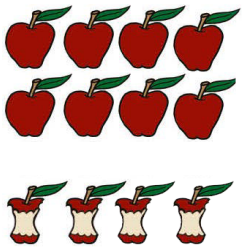

____ – ____

____ = ____

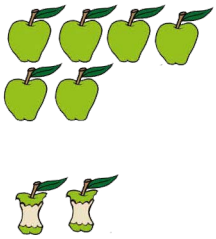

____ – ____

____ = ____

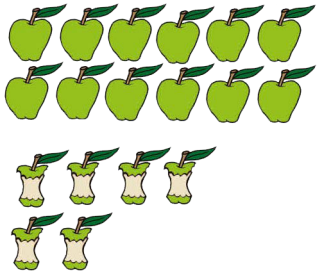

____ – ____

____ = ____

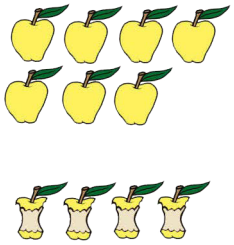

____ – ____

____ = ____

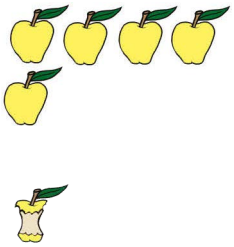

____ – ____

____ = ____